Layer 1

How much of the shape is shaded?

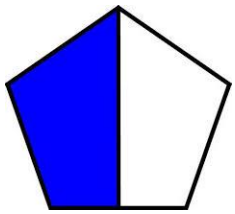

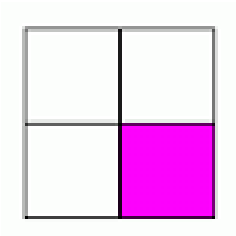

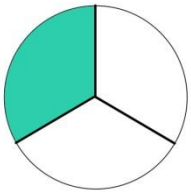

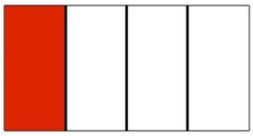

Shade the given amount.

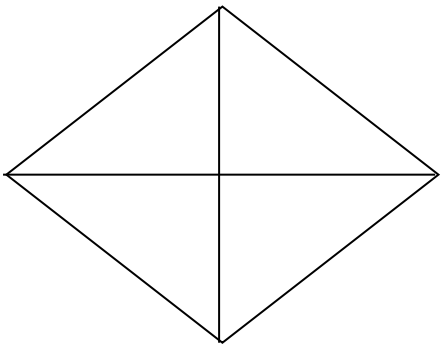

1/4

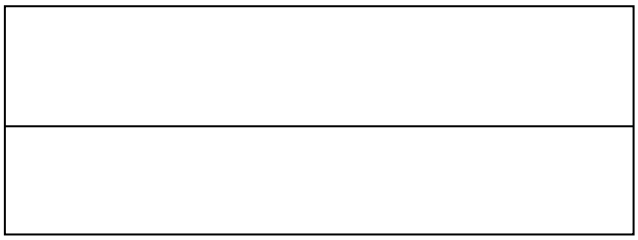

1/2

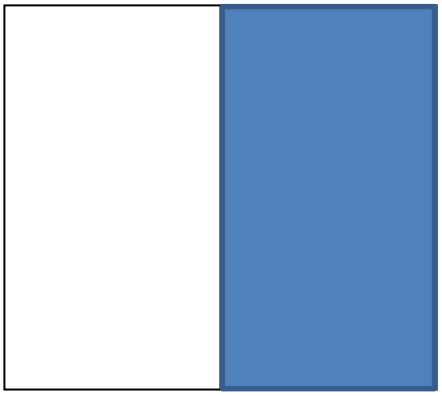

True or false? Sally says that she has shaded one half of this shape.

Is she correct? How do you know?

Layer 2

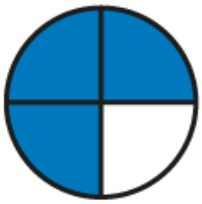

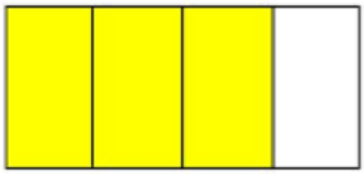

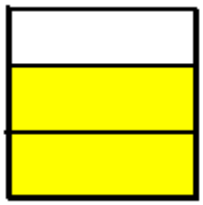

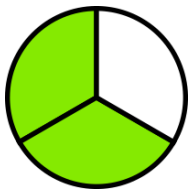

How much of the shape is shaded?

_____ _____ _____ _____

Shade the given amount.

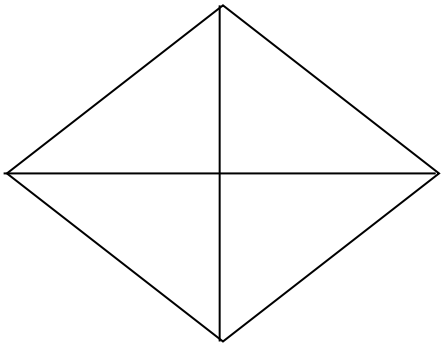

$3/4$

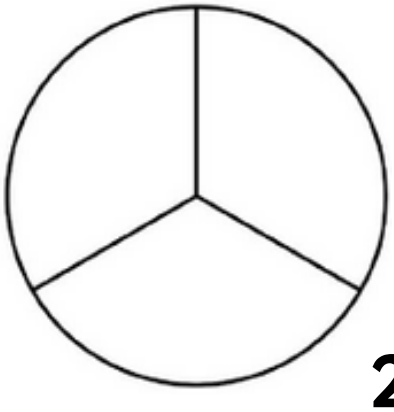

$\frac{2}{3}$

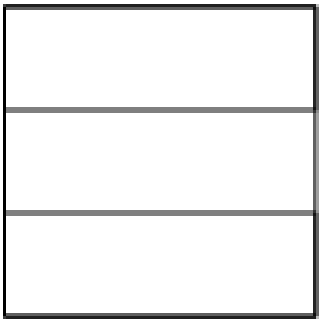

$\frac{2}{3}$

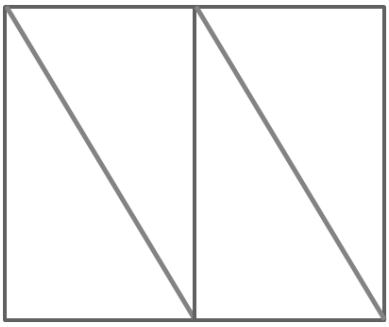

$3/4$